Estimating Distance (American)

Name:

Determine which letter best represents the length / height.

Inch (in)	Foot (ft)	Yard (yd)	Mile (mi)
An inch is about the distance of the last joint of your finger.	A foot is 12 inches. The length of a ruler.	1 yard is the same as 3 feet. From the floor to a door knob is about 1 yard.	A mile is 5,280 feet. Most major roads are at least a mile long.

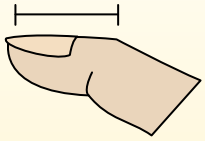
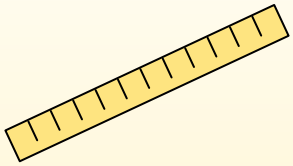
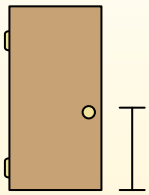
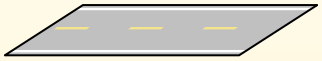

1)

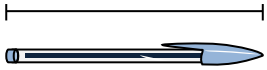

Pen
A. 5 inches
B. 12 inches
C. 1 foot
D. 5 yards

2)

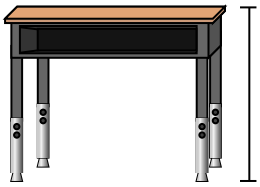

Desk
A. 6 inches
B. 2 yards
C. 2 feet
D. 11 inches

3)

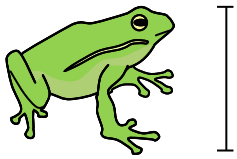

Frog
A. 9 inches
B. 3 inches
C. 1 foot
D. 2 feet

4)

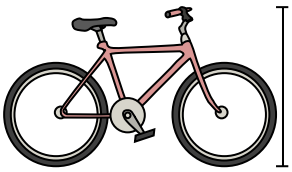

Bicycle
A. 3 inches
B. 1 yard
C. 3 yards
D. 10 inches

5)

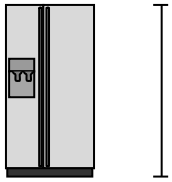

Refrigerator
A. 6 feet
B. 1 foot
C. 12 inches
D. 4 yards

6)

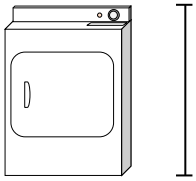

Clothes Dryer
A. 2 feet
B. 1 yard
C. 11 inches
D. 6 inches

7)

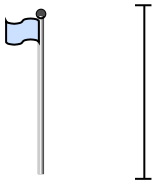

Flag Pole
A. 5 feet
B. 10 yards
C. 1 mile
D. 12 inches

8)

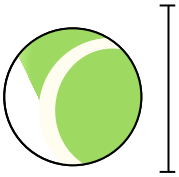

Tennis Ball
A. 1 foot
B. 7 inches
C. 3 inches
D. 2 feet

9)

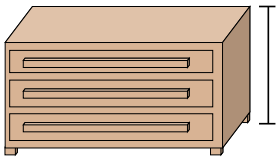

Dresser
A. 18 inches
B. 3 feet
C. 3 yards
D. 12 inches

Answers

1. _____
2. _____
3. _____
4. _____
5. _____
6. _____
7. _____
8. _____
9. _____

1-9	89	78	67	56	44	33	22	11	0

Estimating Distance (American) Name: **Answer Key**

Determine which letter best represents the length / height.

Inch (in)	Foot (ft)	Yard (yd)	Mile (mi)
An inch is about the distance of the last joint of your finger.	A foot is 12 inches. The length of a ruler.	1 yard is the same as 3 feet. From the floor to a door knob is about 1 yard.	A mile is 5,280 feet. Most major roads are at least a mile long.

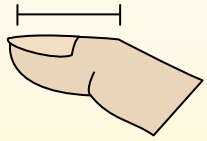
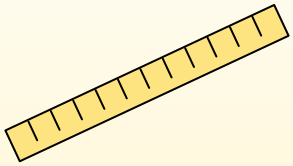
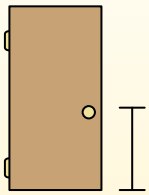
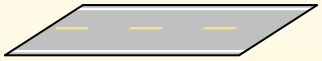

1)

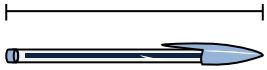

Pen
A. 5 inches
B. 12 inches
C. 1 foot
D. 5 yards

2)

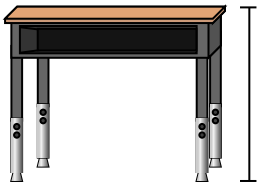

Desk
A. 6 inches
B. 2 yards
C. 2 feet
D. 11 inches

3)

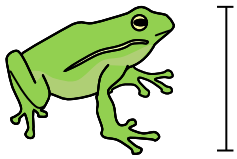

Frog
A. 9 inches
B. 3 inches
C. 1 foot
D. 2 feet

4)

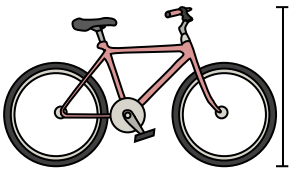

Bicycle
A. 3 inches
B. 1 yard
C. 3 yards
D. 10 inches

5)

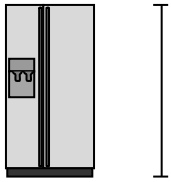

Refrigerator
A. 6 feet
B. 1 foot
C. 12 inches
D. 4 yards

6)

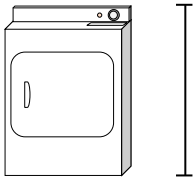

Clothes Dryer
A. 2 feet
B. 1 yard
C. 11 inches
D. 6 inches

7)

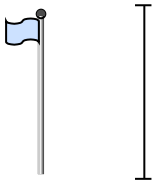

Flag Pole
A. 5 feet
B. 10 yards
C. 1 mile
D. 12 inches

8)

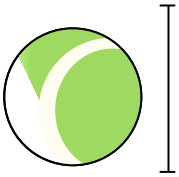

Tennis Ball
A. 1 foot
B. 7 inches
C. 3 inches
D. 2 feet

9)

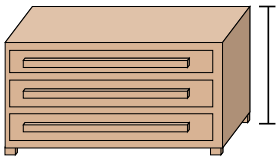

Dresser
A. 18 inches
B. 3 feet
C. 3 yards
D. 12 inches

Answers

1. A
2. C
3. B
4. B
5. A
6. B
7. B
8. C
9. B